ECE 320 - Homework #3

Ideal Diodes, LEDs, AC to DC Converters. Due Monday, January 31st

Please make the subject "ECE 320 HW#3" if submitting homework electronically to Jacob_Glower@yahoo.com (or on blackboard)

Ideal Diodes:

1)

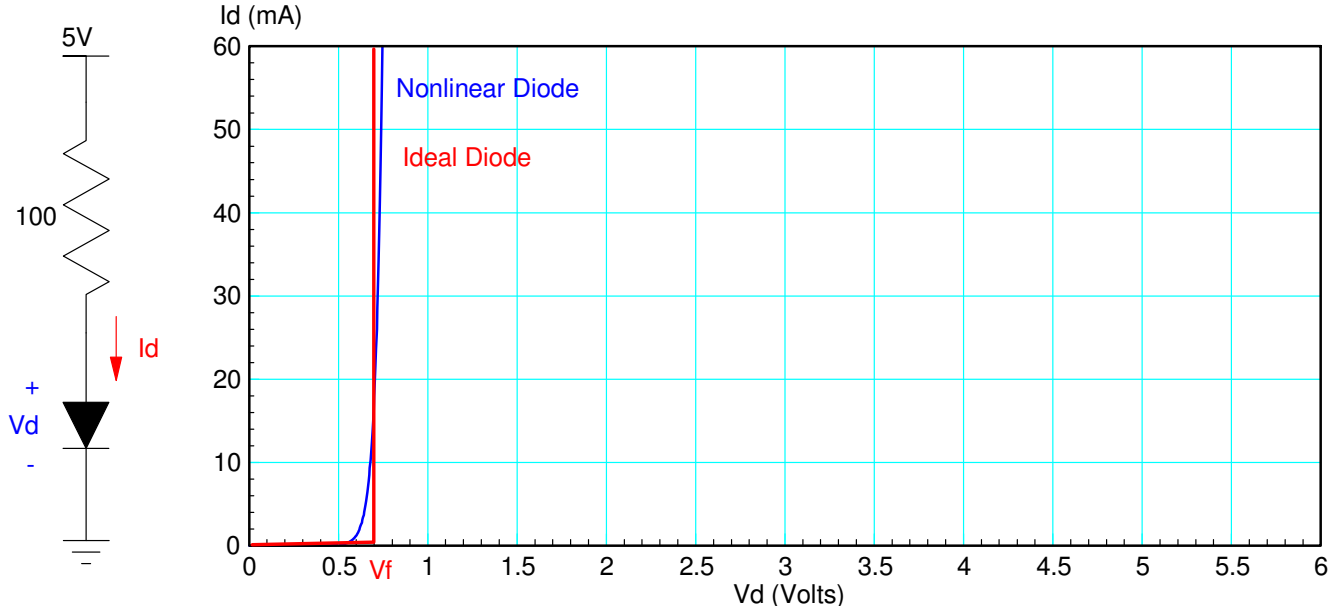

Assume ideal sililcon diodes (Vf = 0.7V). Determine the voltages and currents for the following circuit

2)

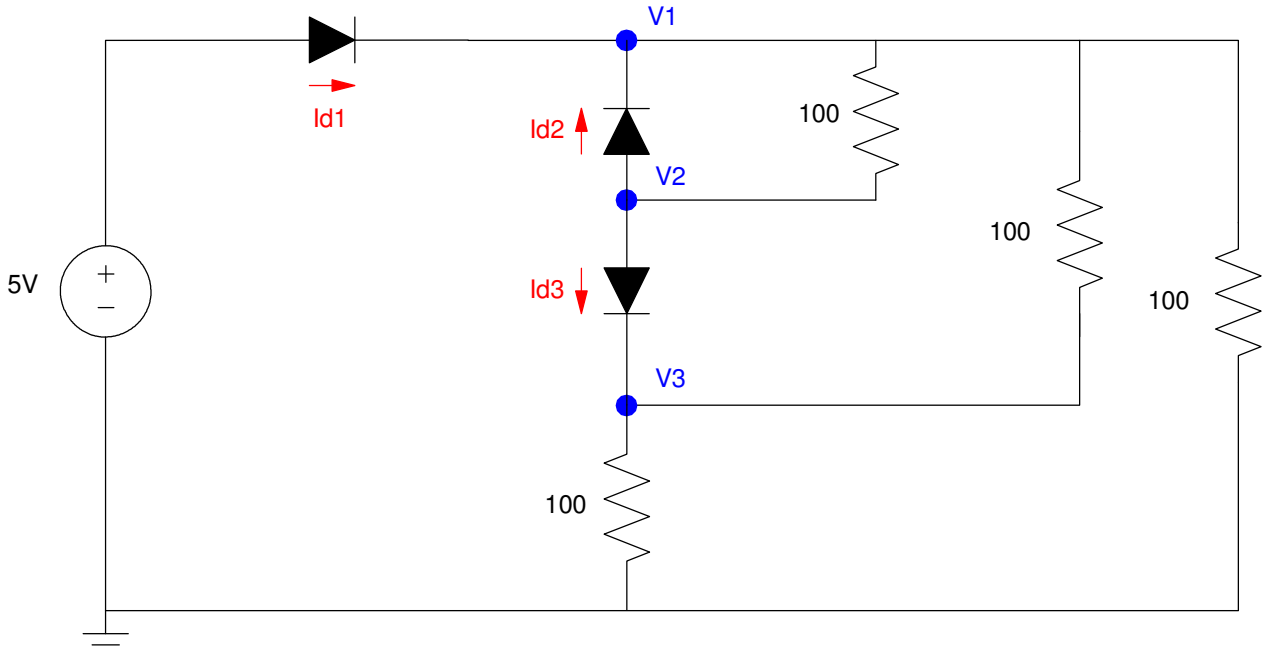

Assume ideal silicon diodes (Vf = 0.7V). Determine the voltages and currents for the following circuit

LEDs

The specifications for a Piranah RGB LED are

Color	Vf @ 20mA	mcd @ 20mA
red	2.0V	10,000
green	3.2V	10,000
blue	3.2V	10,000

1) Design a circuit to drive these LEDs with a 5V source to produce Sky Blue:
   - Red = 7411 mcd (189/255)
   - Green = 10,000 mcd (255/255)
   - Blue = 9490 mcd (242/255)

2) Design a circuit to drive these LEDs with a 5V source producing Olive Green:
   - Red = 4862 mcd (124/255)
   - Green = 6431 mcd (164/255)
   - Blue = 4745 mcd (121/255)

Other colors can be obtained from

https://www.rapidtables.com/web/color/color-wheel.html

AC to DC Converters

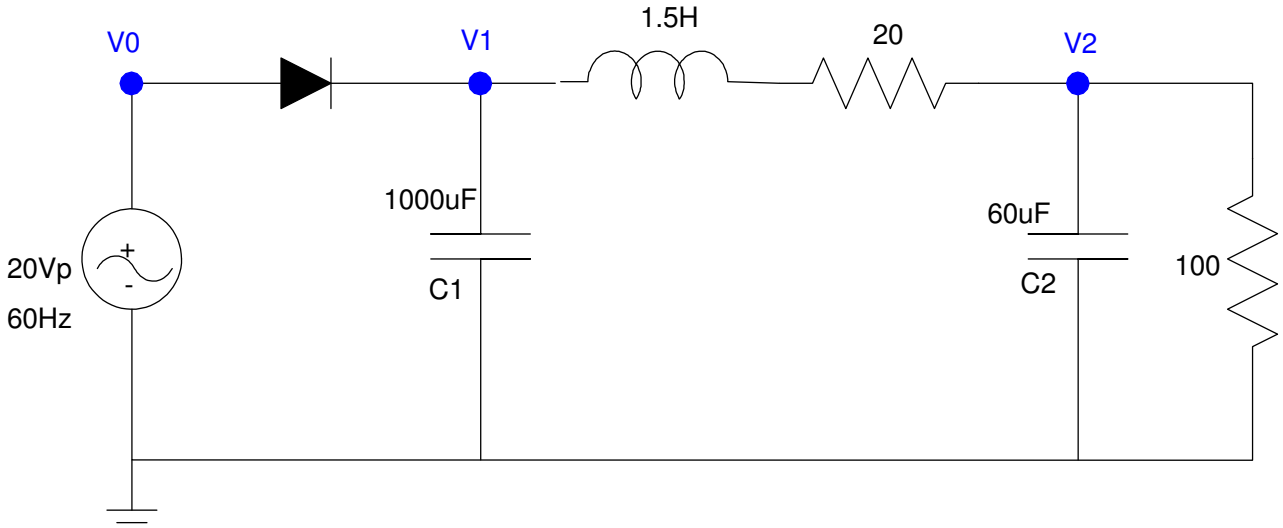

For the circuit below:

5) Determine the votlages at V1 and V2 (DC and AC)

6) Build the circuit in CircuitLab (or similar program) and verify your calculations for problem #5

7) Determine C1 and C2 so that AC voltages are: V1 = 2Vpp and V2 = 250mVpp.

8) Build this circuit in CircuitLab (or similar program) and verify your calculations for problem #7

Circuit for problems 5 - 8