ECE 320 - Homework #1

EE 206 Review, Phasors. Due Wednesday, Janyary 18th

Resistors in series and parallel

1)

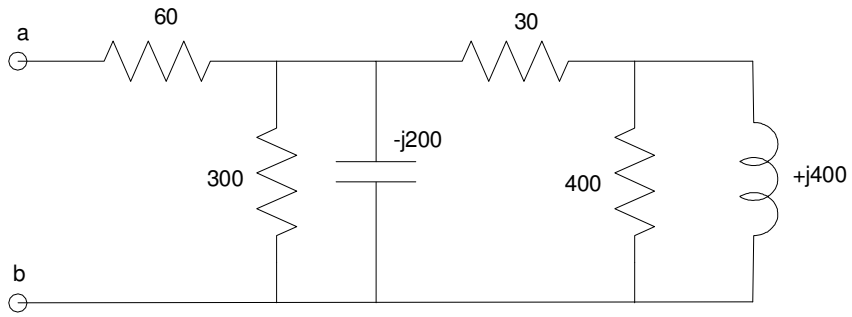

Determine the impedance: Zab

400 || j400 = 200 + j200

(200 + j200) + (30) = 230 + j200

(230 + j200) || (-j200) || (300) = 138.801 - j68.029

(138.801 - j68.029) + (60) = 198.801 - j68.029

ans: Zab = 198.801 - j68.029

2)

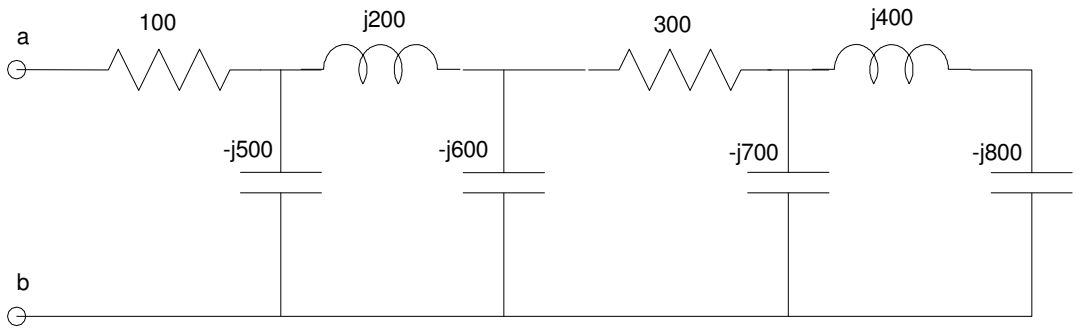

Determine the resistance Rab (it will be a complex number)

(j400) + (-j800) = -j400

(-j400) || (-j700) = -j254.545

(-j254.545) + (300) = 300 - j254.545

(300 - j254.545) || (-j600) = 131.668 - j224.947

(131.668 - j224.947) + (j200) = 131.668 - j24.947

(131.668 - j24.947) || (-j500) = 112.380 - j51.949

(112.380 - j51.949) + (100) = 212.380 - j51.949

ans: Zab = 212.380 - j51.949

3)

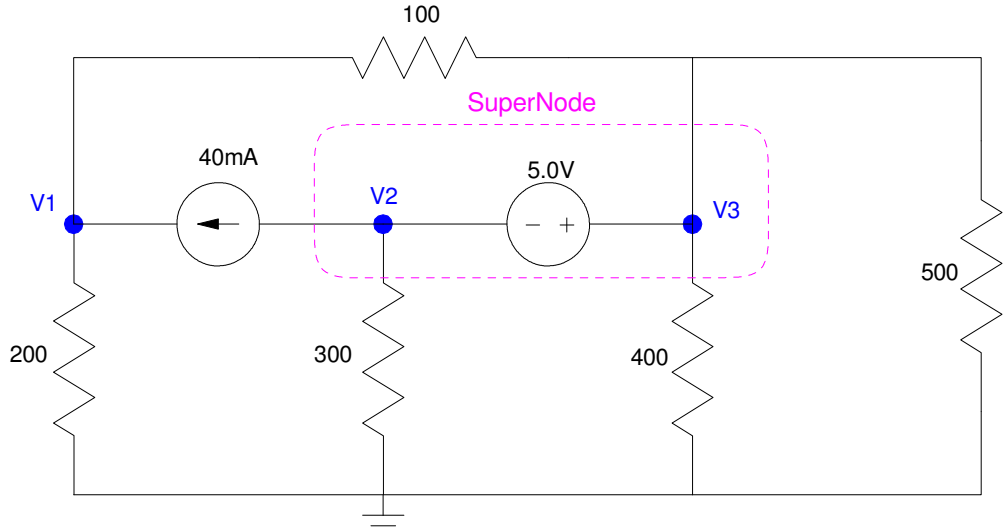

(Voltage Nodes): For the following circuit

r

a) Write the voltage node equations

Start with the easy ones (the votlage source)

$$V_3 - V_2 = 5.0$$

Add two more equations. At node V1

$$\left(\frac{V_1}{200}\right) - 40mA + \left(\frac{V_1 - V_3}{100}\right) = 0$$

Supernode (other supernodes also work)

$$40mA + \left(\frac{V_2}{300}\right) + \left(\frac{V_3 - V_1}{100}\right) + \left(\frac{V_3}{400}\right) + \left(\frac{V_3}{500}\right) = 0$$

b) Solve using Matlab (or similar program)

Group terms

$$V_3 - V_2 = 5$$

$$\left(\frac{1}{200} + \frac{1}{100}\right) V_1 - \left(\frac{1}{100}\right) V_3 = 40mA$$

$$-\left(\frac{1}{100}\right) V_1 + \left(\frac{1}{300}\right) V_2 + \left(\frac{1}{100} + \frac{1}{400} + \frac{1}{500}\right) V_3 = -40mA$$

Place in matrix form

$$\begin{bmatrix} 0 & -1 & 1 \\ \left(\frac{1}{200} + \frac{1}{100}\right) & 0 & \left(\frac{-1}{100}\right) \\ \left(\frac{-1}{100}\right) & \left(\frac{1}{300}\right) & \left(\frac{1}{100} + \frac{1}{400} + \frac{1}{500}\right) \end{bmatrix} \begin{bmatrix} V_1 \\ V_2 \\ V_3 \end{bmatrix} = \begin{bmatrix} 5 \\ 0.04 \\ -0.04 \end{bmatrix}$$

Solve using Matlab

```
snip>> A = [0,-1,1 ; 1/200+1/100,0,-1/100 ; -1/100,1/300,1/100+1/400+1/500]

         0   -1.0000    1.0000
    0.0150         0   -0.0100
   -0.0100    0.0033    0.0145

>> B = [5;0.04;-0.04]

    5.0000
    0.0400
   -0.0400

>> V = inv(A)*B

V1    2.8657
V2   -4.7015
V3    0.2985
```

c)

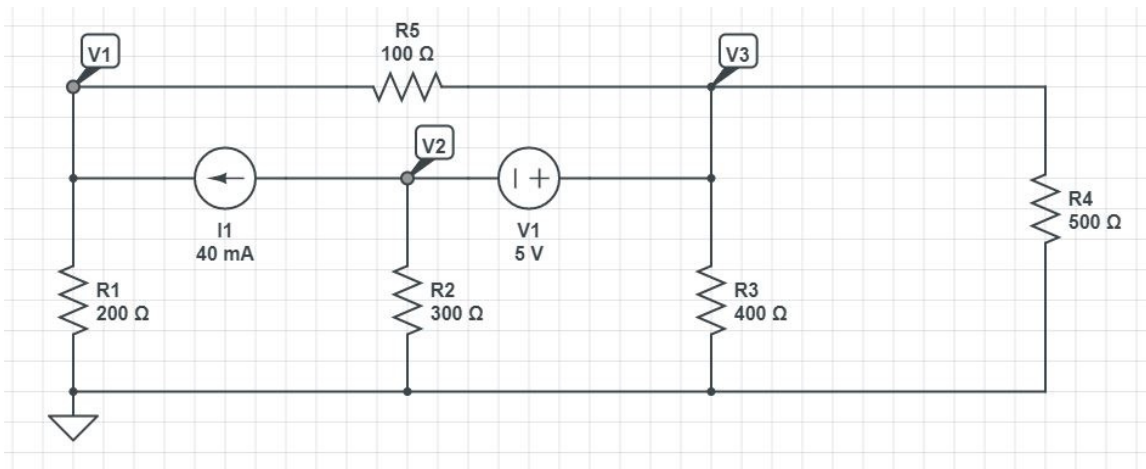

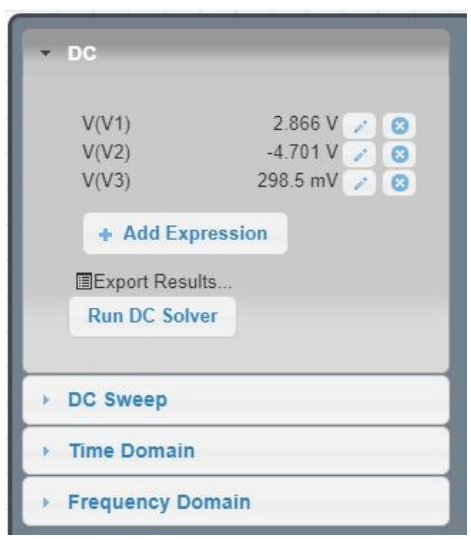

Check your answers in CircuitLab (or similar circuit simulator)

4)

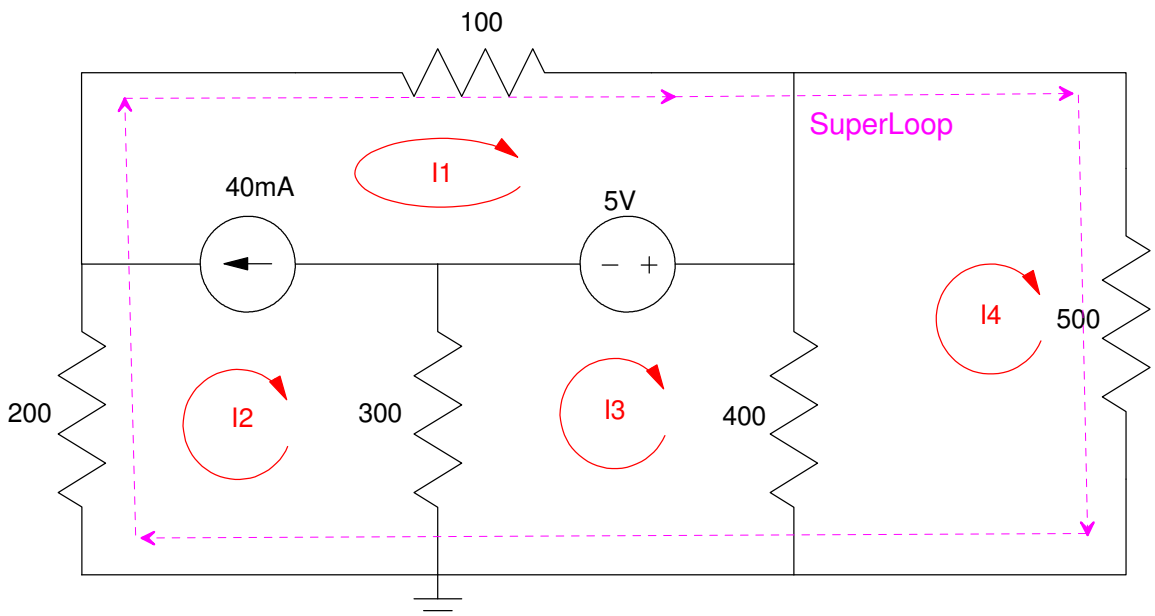

(Current Loops) For the following circuit

a) Write the current loop equations

Start with the easy one (the current source)

$$I_1 - I_2 = 40mA$$

Loop I3

$$300(I_3 - I_2) - 5 + 400(I_3 - I_4) = 0$$

Loop I4

$$400(I_4 - I_3) + 500I_4 = 0$$

SuperLoop

$$200I_2 + 100I_1 + 500I_4 = 0$$

b) Solve using Matlab (or similar program)

Group terms

$$I_1 - I_2 = 40mA$$

$$-300I_2 + 700I_3 - 400I_4 = 5$$

$$-400I_3 + 900I_4 = 0$$

$$100I_1 + 200I_2 + 500I_4 = 0$$

Place in matrix form

$$\begin{bmatrix} 1 & -1 & 0 & 0 \\ 0 & -300 & 700 & -400 \\ 0 & 0 & -400 & 900 \\ 100 & 200 & 0 & 500 \end{bmatrix} \begin{bmatrix} I_1 \\ I_2 \\ I_3 \\ I_4 \end{bmatrix} = \begin{bmatrix} 0.04 \\ 5 \\ 0 \\ 0 \end{bmatrix}$$

Solve using Matlab

```
>> A = [1,-1,0,0 ; 0,-300,700,-400 ; 0,0,-400,900 ; 100,200,0,500]

     1    -1     0     0
     0  -300   700  -400
     0     0  -400   900
   100   200     0   500

>> B = [0.04;5;0;0]

    0.0400
    5.0000
         0
         0

>> I = inv(A)*B

    0.0257
   -0.0143
    0.0013
    0.0006

>> mA = I * 1000

   25.6716
  -14.3284
    1.3433
    0.5970
```

c)

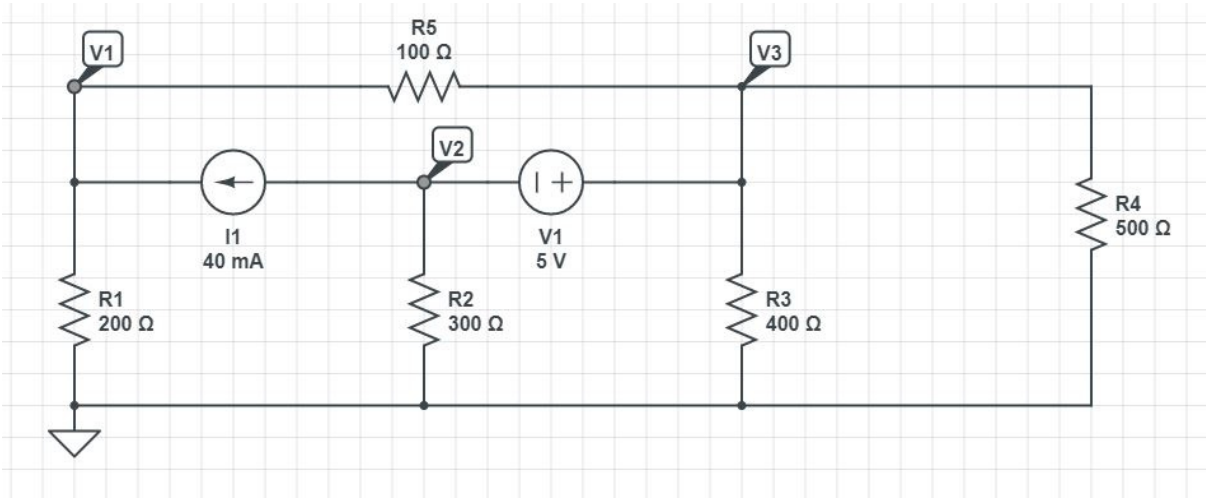

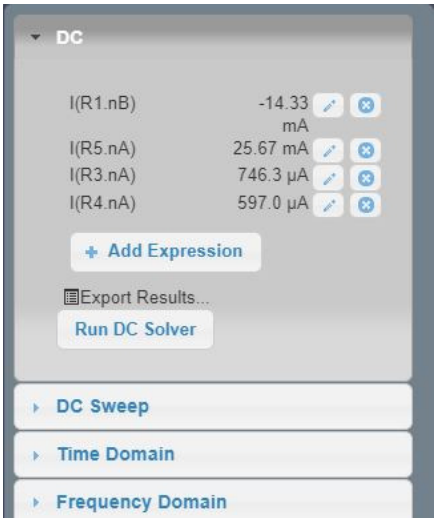

Check your answers in CircuitLab (or similar circuit simulator)

5) Assume Vin contains a DC and AC signal:

$$V_1 = 10 + 4\sin(600t)$$

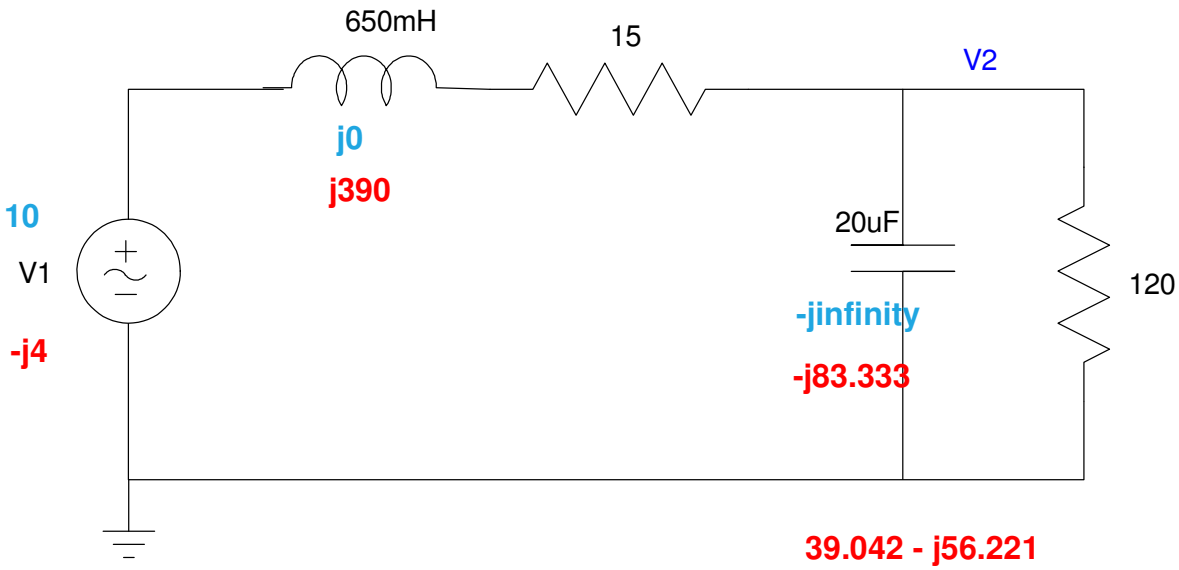

DC (blue) & AC (red) circuit

a) Determine the voltage, V2, using phasor analysis

DC: V1 = 10

$$V_2 = \left(\frac{120}{120+15}\right)10$$

$$V_2 = 8.889V$$

AC: V1 = 4 sin(600t)

$$V_1 = 0 - j4$$

$$C \rightarrow \frac{1}{j\omega C} = -j83.333\Omega$$

$$L \rightarrow j\omega L = j390\Omega$$

$$120\Omega || -j83.333\Omega = 39.042 - j56.221$$

$$V_2 = \left(\frac{39.042 - j56.221}{(39.042 - j56.221) + (15 + j390)}\right)(0 - j4)$$

$$V_2 = -0.562 + j0.583$$

meaning

$$v_2(t) = -0.562\cos(600t) - 0.582\sin(600t)$$

The total answer is DC + AC

$$v_2(t) = 8.889 - 0.562\cos(600t) - 0.582\sin(600t)$$

b) Check your answer using CircuitLab (or similar program)

Note: polar form is easier to see in lab. The AC term is

$$V_2 = -0.562 + j0.583 = 0.810\angle 133.975^0$$

which has a peak-to-peak voltage of twice this

$$V_{2pp} = 1.619V_{pp}$$

From CircutLab:

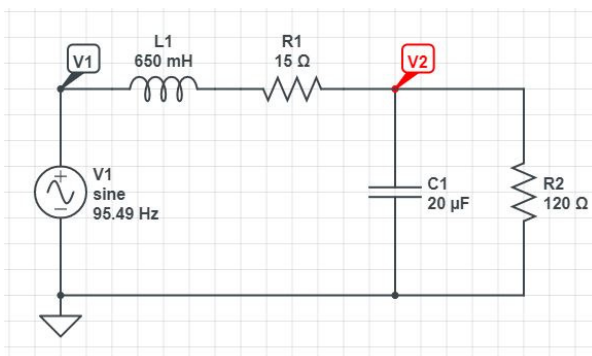

V2 (orange line)

- max = 9.693V
- min = 8.085V

DC = average(max, min)

DC = 8.889V *vs. 8.889V calculated*

AC = max - min

AC = 1.608Vpp *vs. 1.619Vpp calculated*

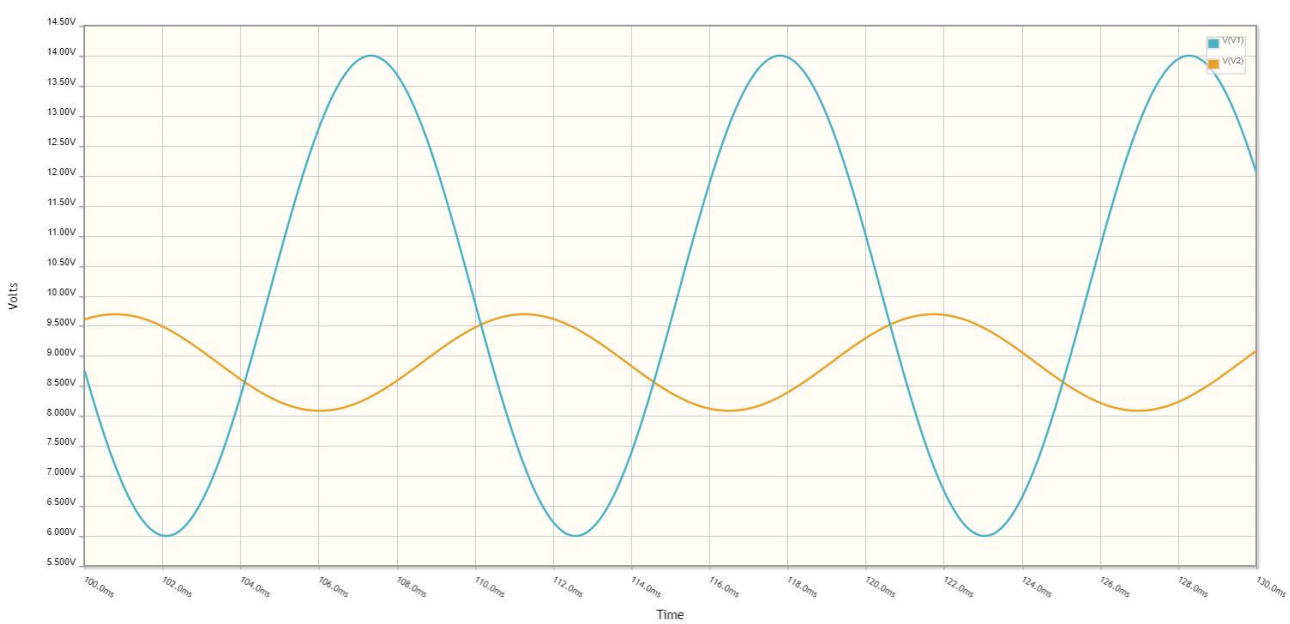

The time delay to V2 gives the phase shift (should be +134 degrees or -226 degrees)