Homework #5: ECE 461/661

Block Diagrams, Canonical Forms, Electrical Circuits. Due Monday, September 19th

Block Diagrams

1)

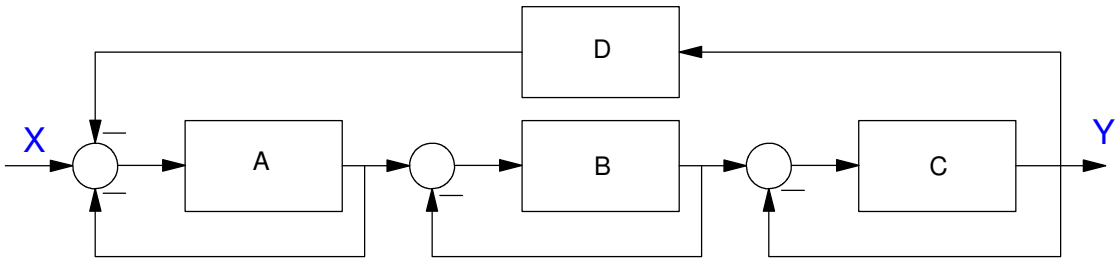

Determine the transfer function from X to Y

2)

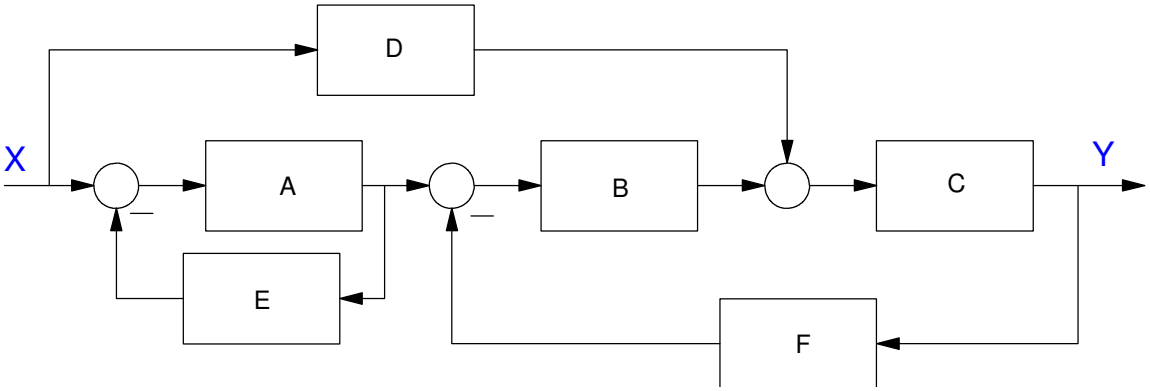

Determine the transfer funciton from X to Y

Canonical Forms

3) Give two different state-space models that produce the following transfer function

$$Y = \left(\frac{30s+30}{(s+2)(s+3)(s+4)} \right) U$$

Electrical Ciruits

4)

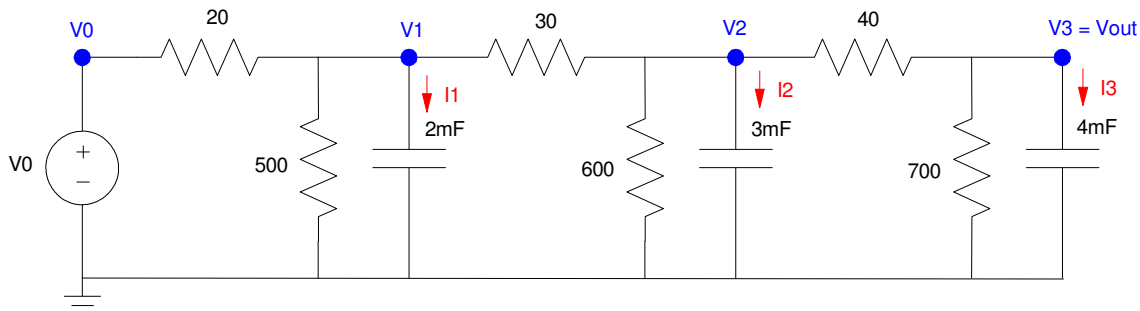

Using state-space methods, find the transfer function from V0 to V3

5) Using state-space methods, find the transfer function from V0 to V2

Problem 4 & 5

6)

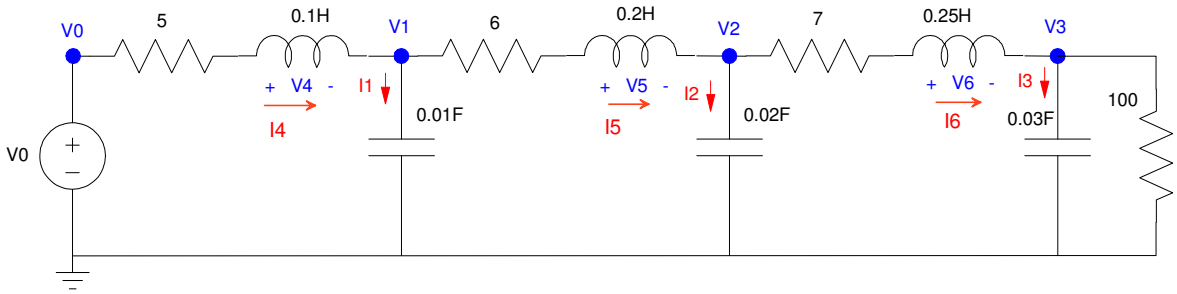

Express the dynamics for the following RLC circuit in state-space form.
   - Find the transfr function from V0 to V3

7) Assume V0 = 0. Specify the initial conditions so that the total energy at t = 0 is 1.0 Joules and
   - The transients decay as slow as possible
   - The transients decay as fast as possible

Problem 6 & 7